Gravity Worksheet

If Gravity pulls things down…

Circle the ball that moves the fastest. Both balls are the same size and weight.

1.

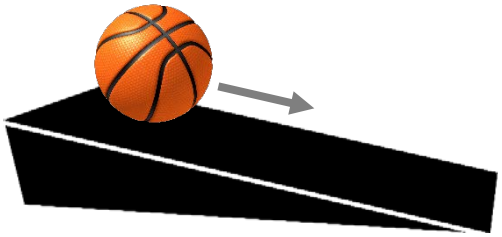

2.

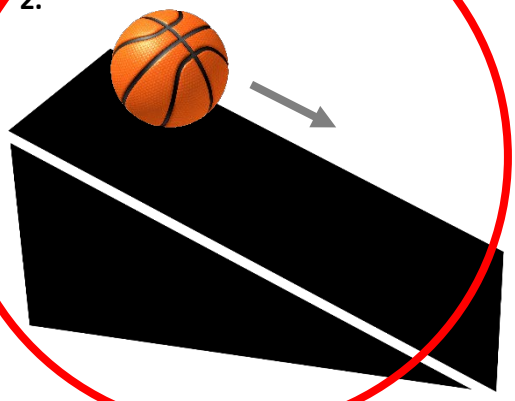

If gravity pulls heavier things more…

Circle the ball that will fall the fastest. Ball 2 has more mass.

1.

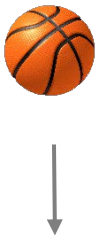

2.

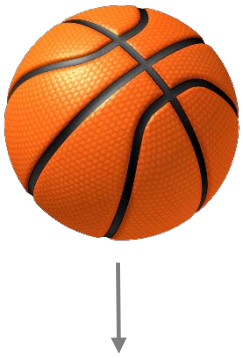